Name _____ Class _____ Date _____

3-6 Standardized Test Prep

Constructing Parallel and Perpendicular Lines

Multiple Choice

For Exercises 1–3, choose the correct letter.

1.

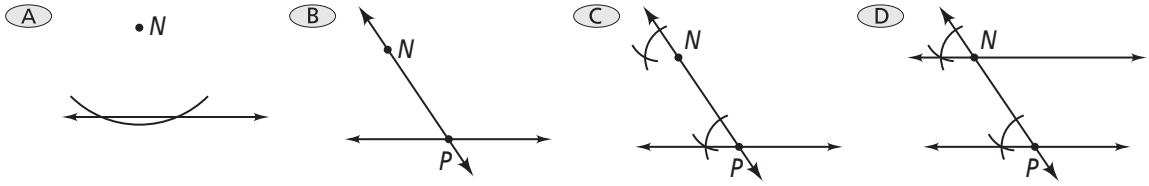

Which diagram below shows the first step in parallel line construction on a point outside a line?

2.

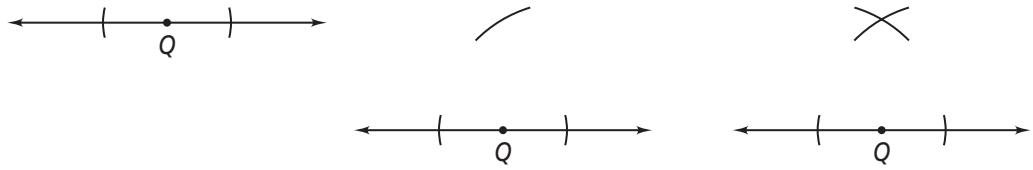

What kind of line is being constructed in this series of diagrams?

F parallel G perpendicular H congruent I similar

3.

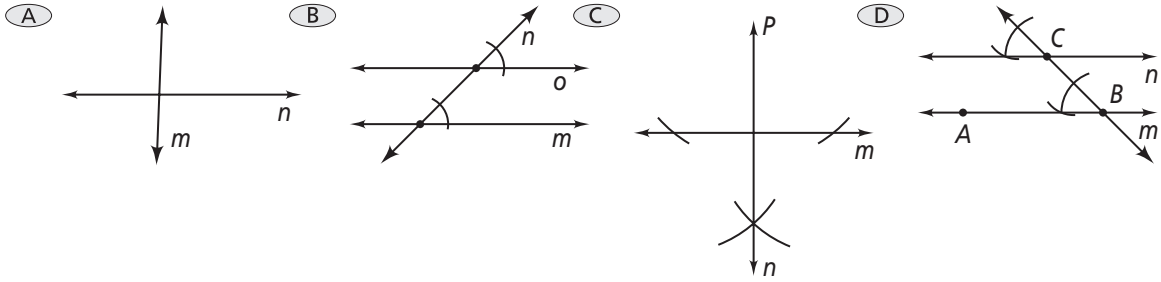

Which diagram below shows line *m* parallel to line *n?*

Short Response

4.

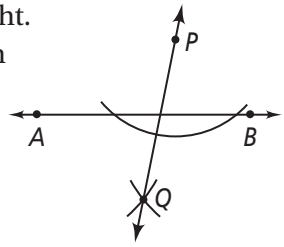

Error Analysis Explain the error in the construction at the right. The student is attempting to draw a perpendicular line through a point not on the line.

Copyright © by Pearson Education, Inc., or its affiliates. All Rights Reserved.